Daily Arithmetic Practice

Week 6 **Day 1**

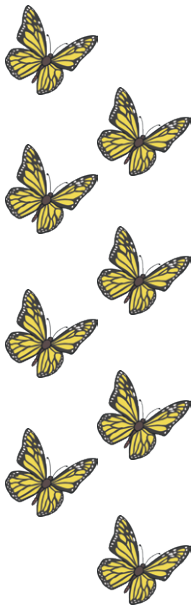

$- 1 = \square$

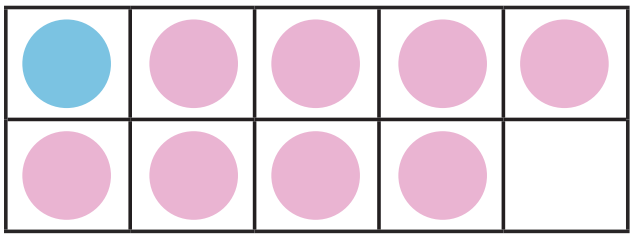

$12 = \square + \square$

$\square + \square = 9$

$14 - 10 = \square$

visit twinkl.com

Daily Arithmetic Practice

Week 6 **Day 2**

13 − 11 = ☐	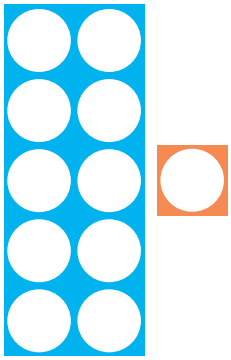 − 8 = ☐
5 = ☐ + 4	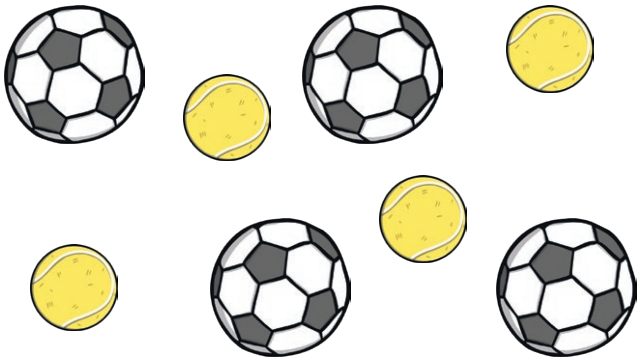 4 + 4 = ☐

visit twinkl.com

Daily Arithmetic Practice

Week 6 **Day 3**

$2 + \square = 9$

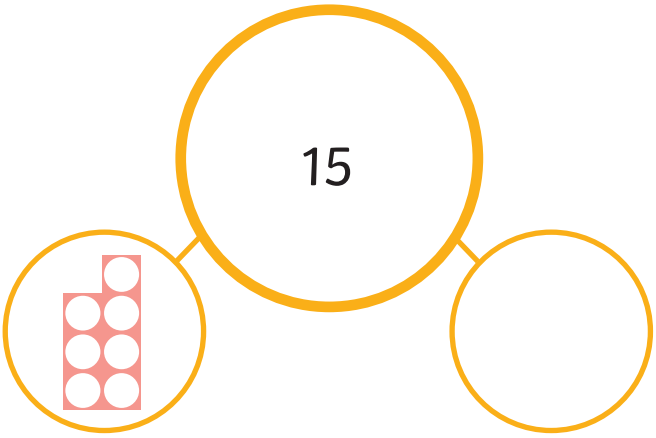

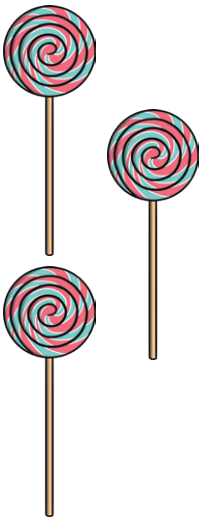

$+ 9 = \square$

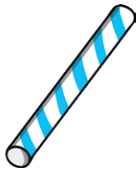

$+ 19 = \square$

visit twinkl.com

Daily Arithmetic Practice

Week 6 **Day 4**

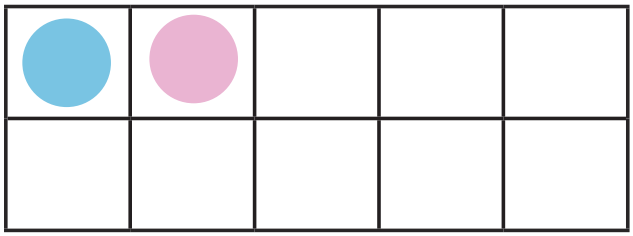

1 + 1 = ☐

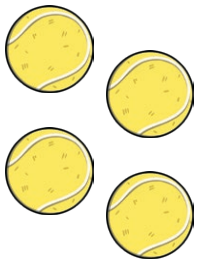

+ 6 = ☐

16 − 12 = ☐

☐ = 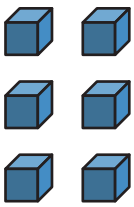 + 1

visit twinkl.com

Daily Arithmetic Practice

Week 6 **Day 5**

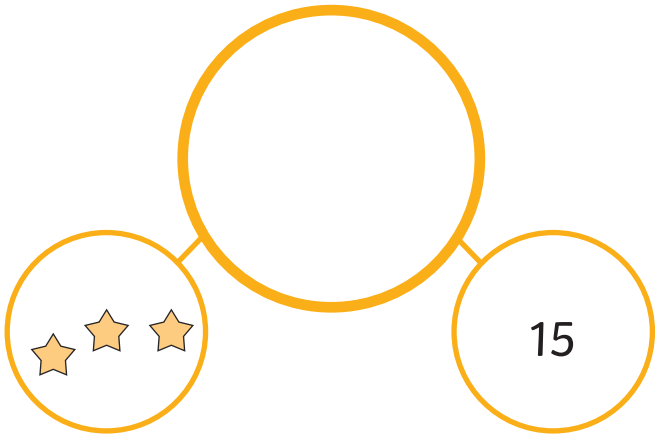

$\square = 0 + 6$

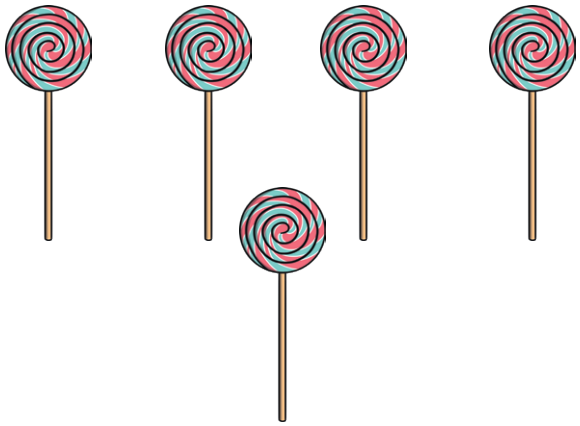

$5 - 4 = \square$

$8 + 4 = \square$

visit twinkl.com