Daily Arithmetic Practice

Week 5 **Day 1**

$6 + \square = 15$

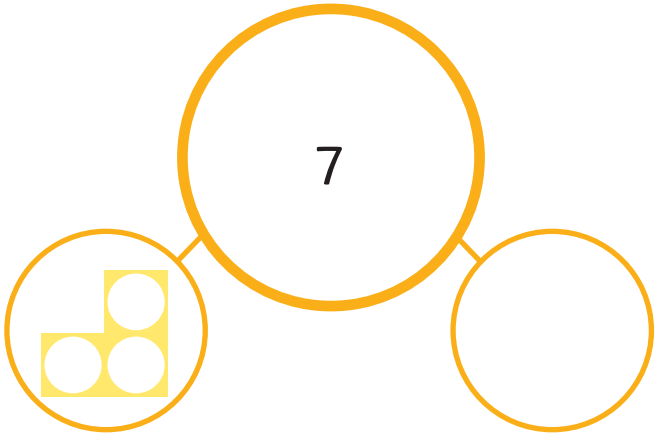

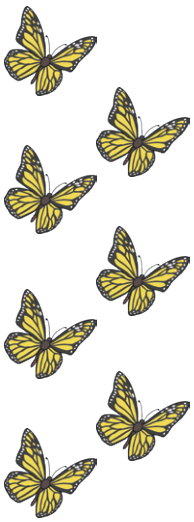

$+ 5 = \square$

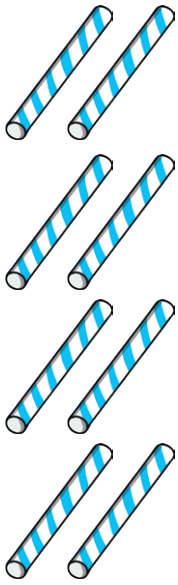

$+ 1 = \square$

visit twinkl.com

Daily Arithmetic Practice

Week 5 **Day 2**

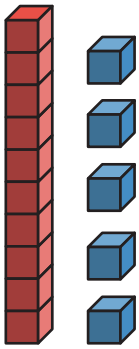

$- 2 = \square$

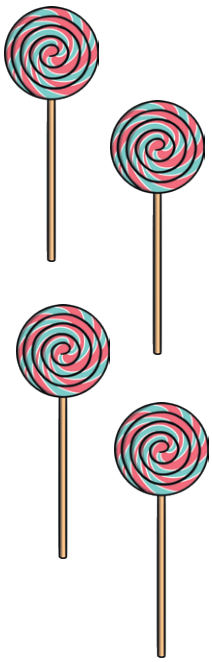

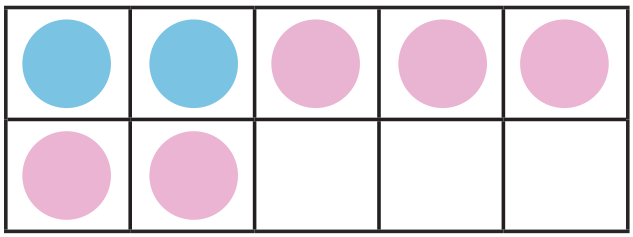

$8 = \square +$

$\square + \square = 7$

$10 + 10 = \square$

visit twinkl.com

Daily Arithmetic Practice

Week 5 **Day 3**

19 − 9 = ☐	14 + ☐ = ☐
16 = ☐ + 7	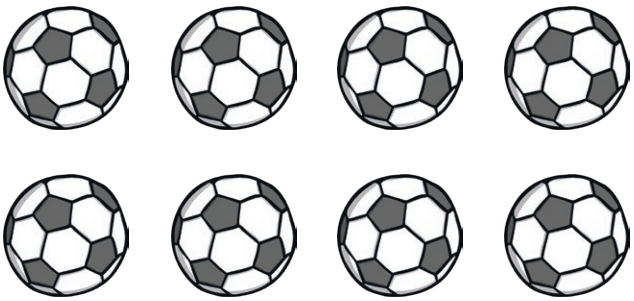 8 − 0 = ☐

visit twinkl.com

Daily Arithmetic Practice

Week 5 **Day 4**

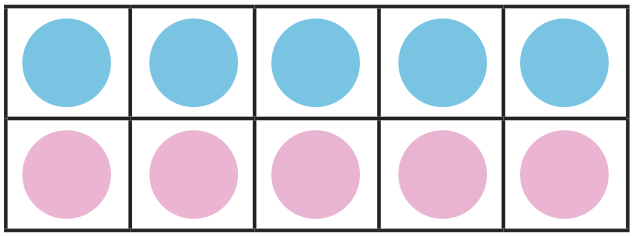

5 + 5 = ☐

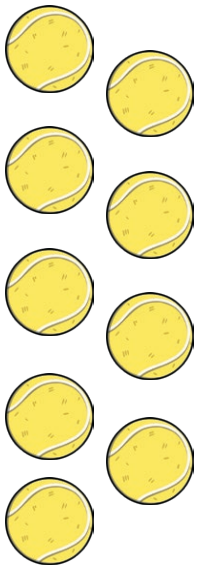

+ 11 = ☐

6 − 4 = ☐

☐ = 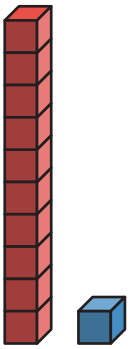 + 3

visit twinkl.com

Daily Arithmetic Practice

Week 5 **Day 5**

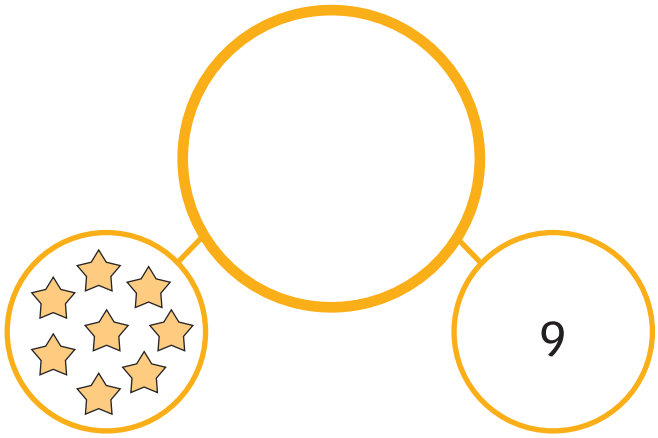

$\square = 16 + 3$

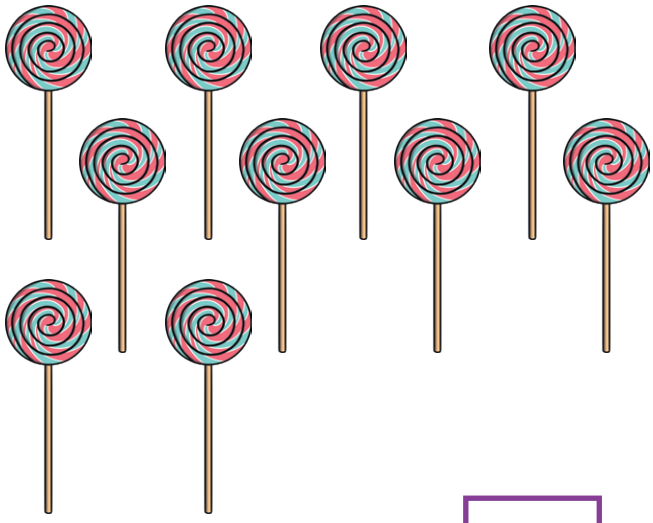

$10 - 9 = \square$

$1 + 8 = \square$

visit twinkl.com