Daily Arithmetic Practice

Week 4 **Day 1**

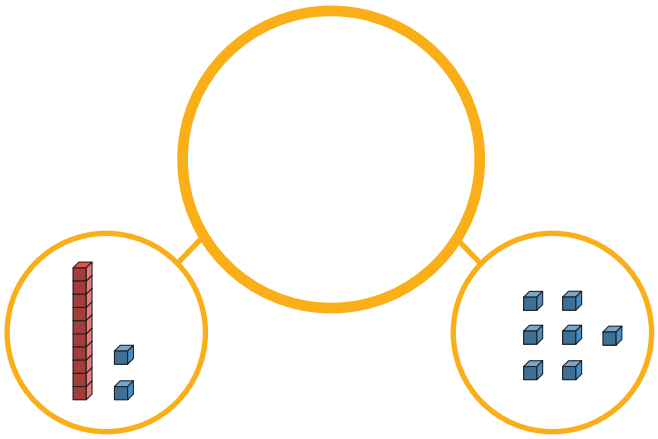

$\square = 12 - 6$

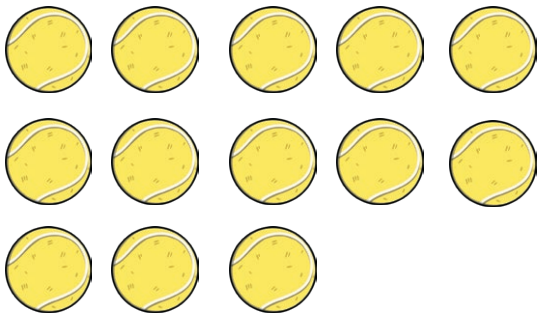

$13 - 4 = \square$

$7 + 0 = \square$

visit twinkl.com

Daily Arithmetic Practice

Week 4 **Day 2**

11 + ☐ = 18

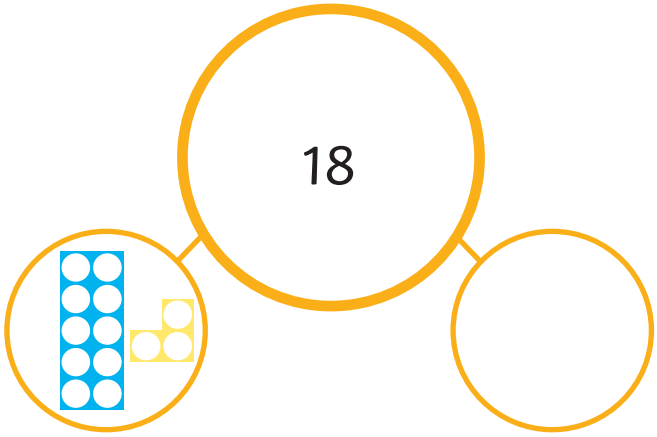

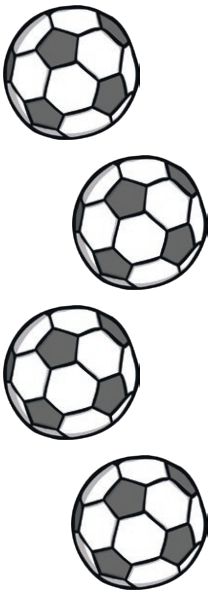

+ 2 = ☐

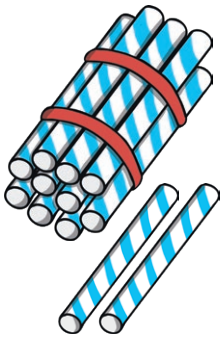

+ 3 = ☐

visit twinkl.com

Daily Arithmetic Practice

Week 4 **Day 3**

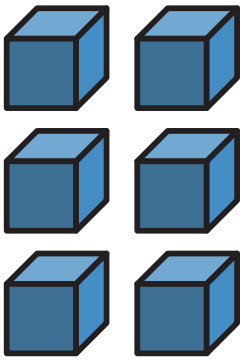

+ 9 = ☐

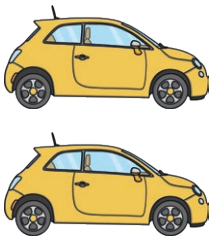

12 = ☐ +

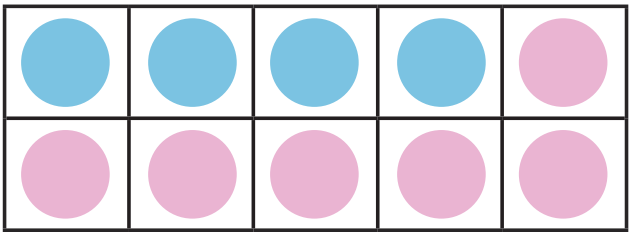

☐ + ☐ = 10

9 = 14 − ☐

visit twinkl.com

Daily Arithmetic Practice

Week 4 **Day 4**

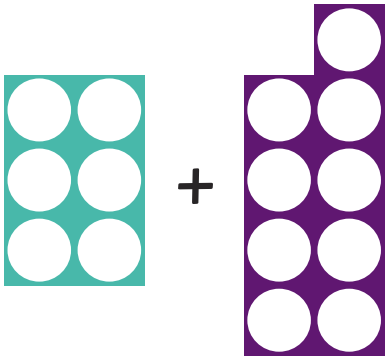

9 − 9 = ☐

+ = ☐

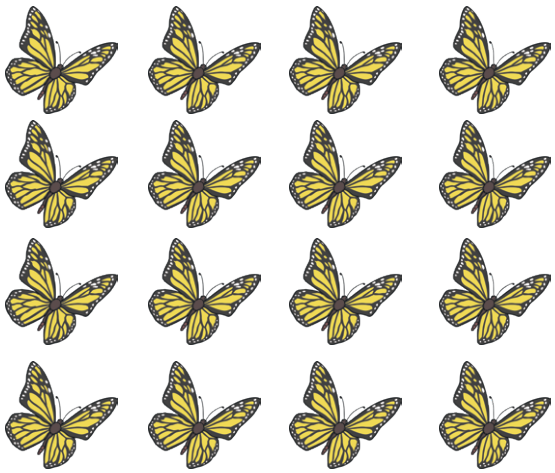

7 = ☐ + 5

16 − 10 = ☐

visit twinkl.com

Daily Arithmetic Practice

Week 4 **Day 5**

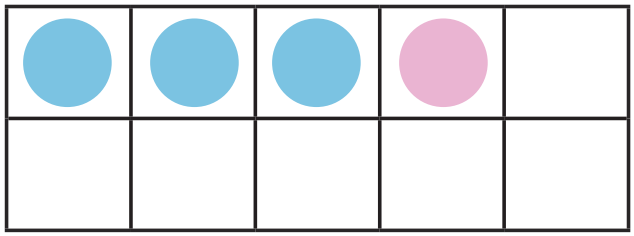

3 + 1 = ☐

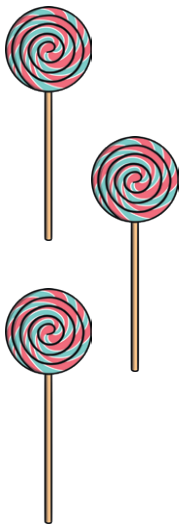

+ 10 = ☐

20 − 4 = ☐

☐ = 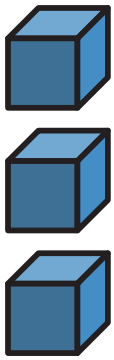 + 0

visit twinkl.com