Daily Arithmetic Practice

Week 2 **Day 1**

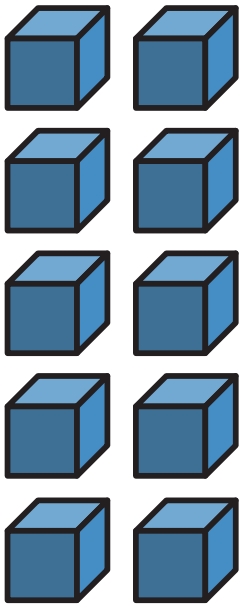

− 3 = ☐

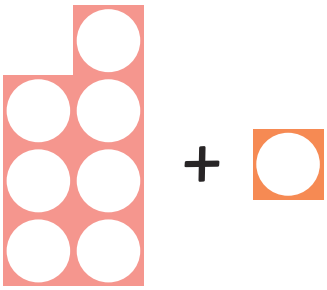

+ ○ = ☐

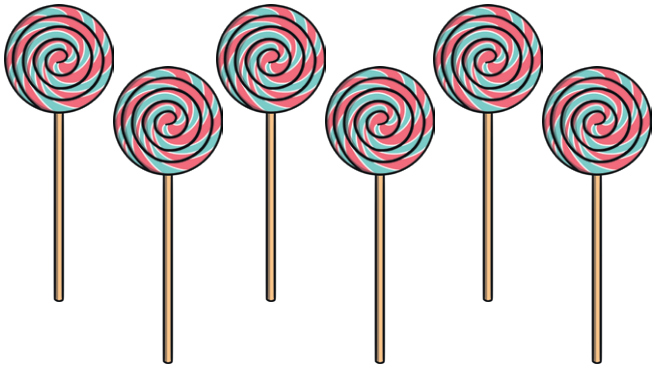

5 = ☐ + 2

6 − 3 = ☐

visit twinkl.com

Daily Arithmetic Practice

Week 2 **Day 2**

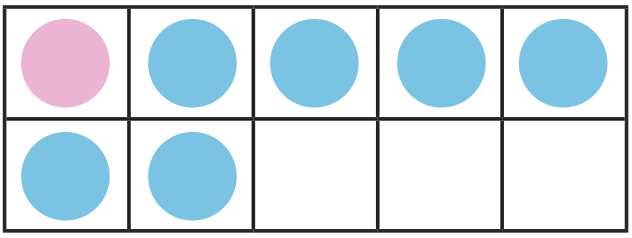

1 + ☐ = 7

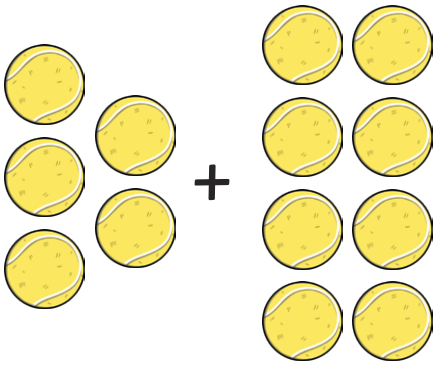

+ = ☐

4 − 3 = ☐

☐ = 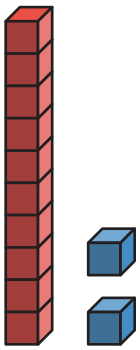 + 5

visit twinkl.com

Daily Arithmetic Practice

Week 2 **Day 3**

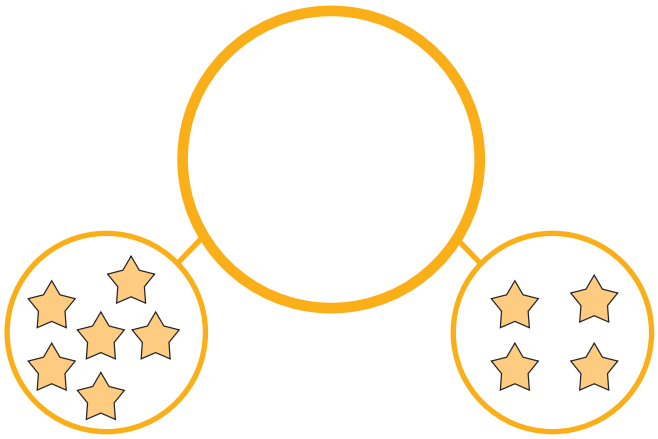

$7 - 2 - 1 = \square$

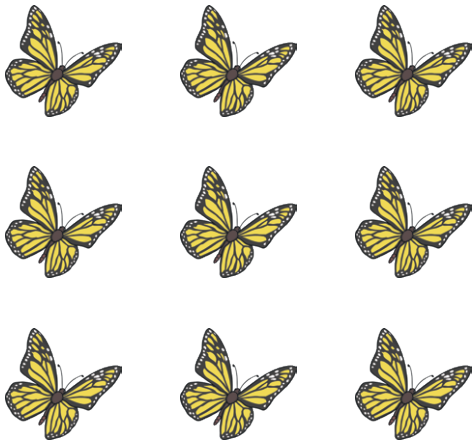

$9 - 4 = \square$

$1 + 7 = \square$

visit twinkl.com

Daily Arithmetic Practice

Week 2 **Day 4**

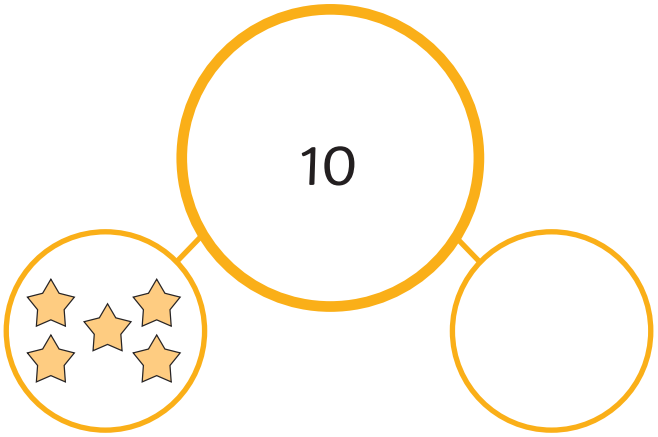

$6 + \square = 8$

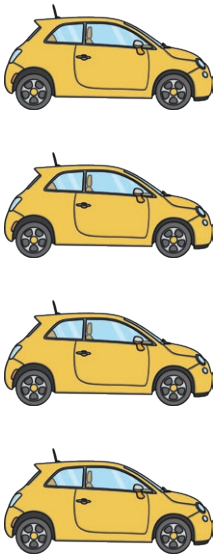

$- 4 = \square$

$+ 6 = \square$

visit twinkl.com

Daily Arithmetic Practice

Week 2 **Day 5**

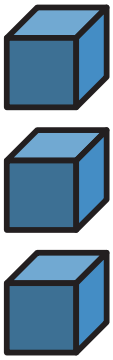

+ 9 = ☐

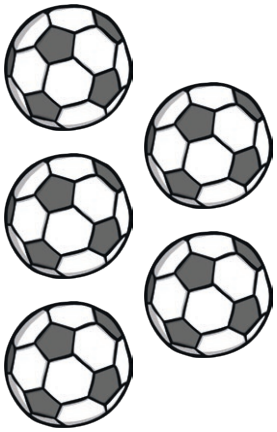

+ ☐ = 8

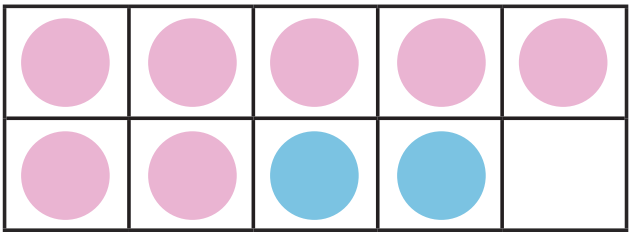

7 + 2 = ☐

2 = 8 − ☐

visit twinkl.com