Daily Arithmetic Practice

Week 3 **Day 1**

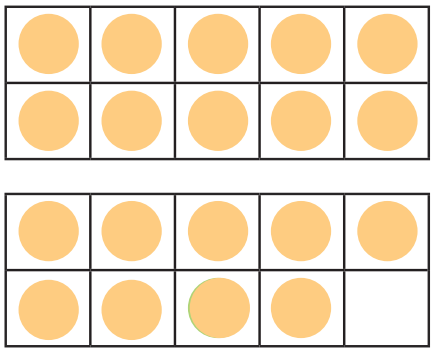

19 − 5 = ☐

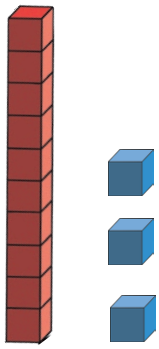

+ 7 = ☐

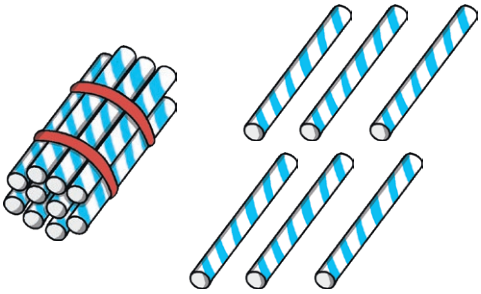

11 + 4 = ☐

16 = ☐ − 3

visit twinkl.com

Daily Arithmetic Practice

Week 3 **Day 2**

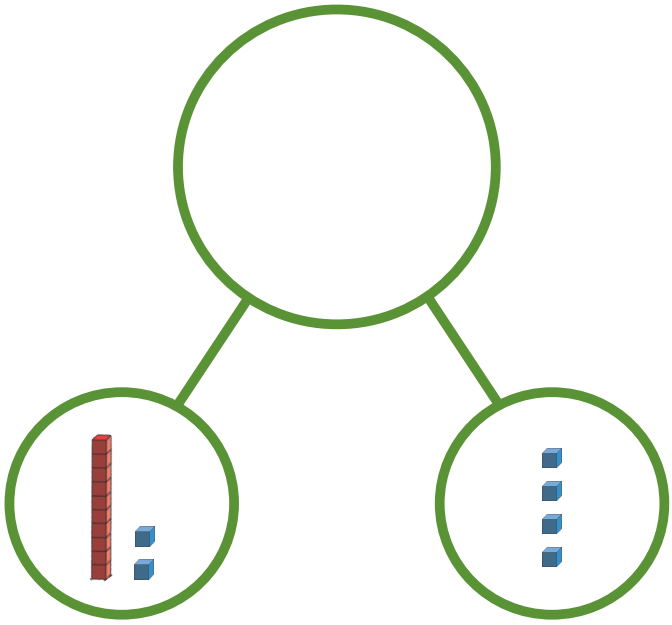

☐ = 20 − 6

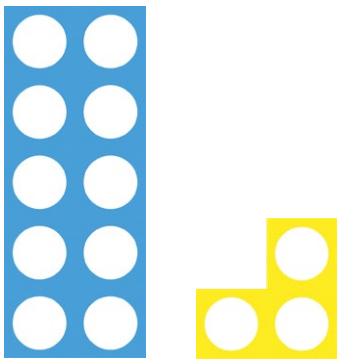

13 − 0 = ☐

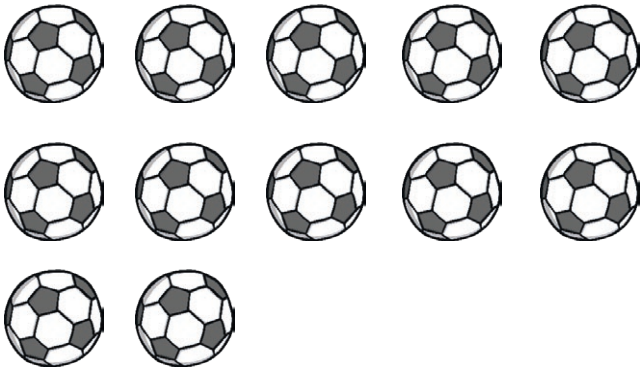

12 + ☐ = 20

visit twinkl.com

Daily Arithmetic Practice

Week 3 **Day 3**

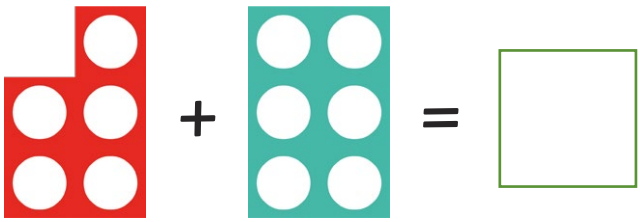

+ = ☐

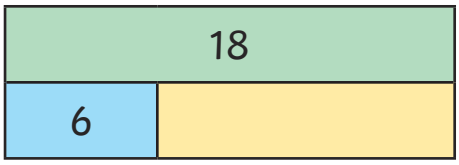

6 + ☐ = 18

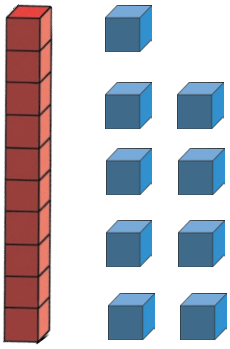

− 4 = ☐

13 + ☐ = 20

visit twinkl.com

Daily Arithmetic Practice

Week 3 **Day 4**

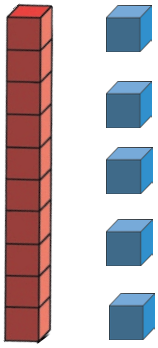

+ 5 = ☐

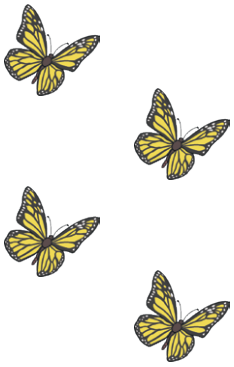

14 = ☐ +

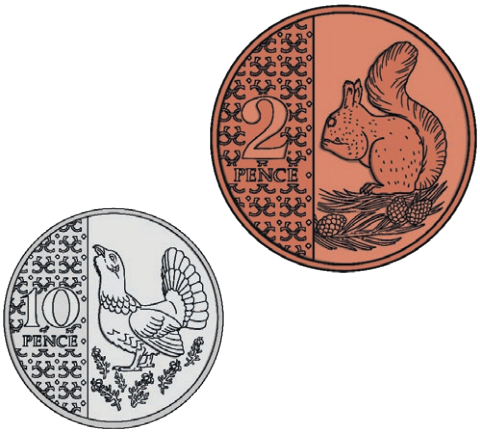

☐ p

11 = 19 − ☐

visit twinkl.com

Daily Arithmetic Practice

Week 3 **Day 5**

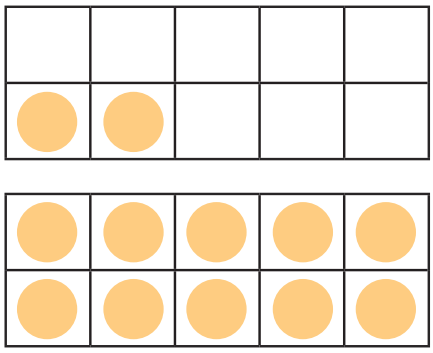

12 + 8 = ☐

11 + 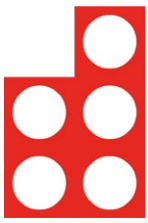 = ☐

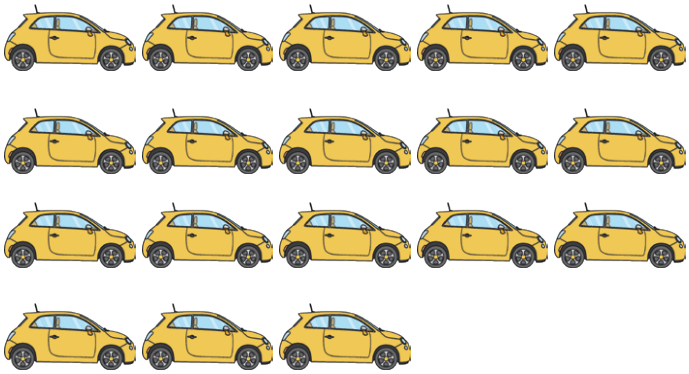

14 = ☐ + 1

18 − 3 = ☐

visit twinkl.com